PRACTICE PROBLEMS – TEST II

1) SHOW BY EQUATION HOW YOU WOULD PREPARE THE INDICATED PRODUCTS FROM THE GIVEN STARTING MATERIAL

a) 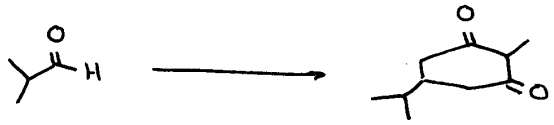

b) 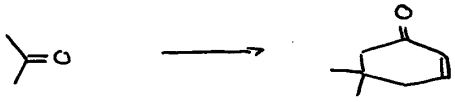

c) 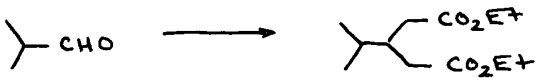

d) 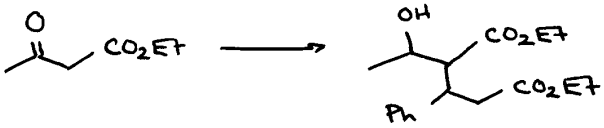

e) 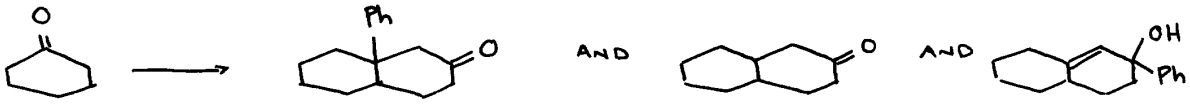

EACH SEPARATELY

f) 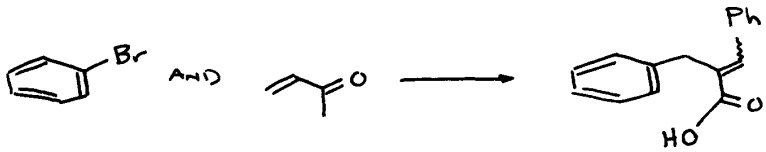

g) 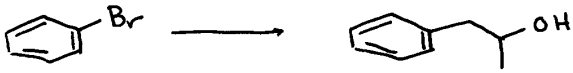

h) 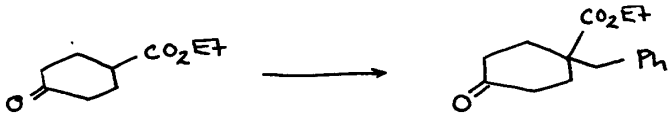

2) GIVE THE MAJOR PRODUCT FOR EACH OF THE FOLLOWING:

a) 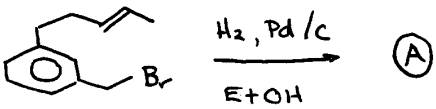

(A)

b) 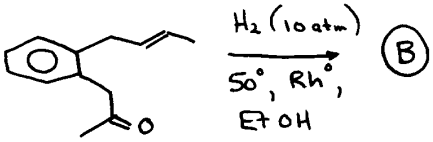

(B)

c) 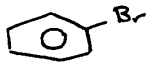

1) Mg°, Et_2O
2) CH_3CN
3) $H_3O^+_{(aq)}$

C

Br_2
$H^+_{(CAT)}$

D

d) 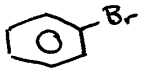

1) 2 equiv Li°, Et_2O
2) CO_2
3) $H_3O^+_{(aq)}$

E

1) $SOCl_2$
2) Me_2CuLi, Et_2O
3) H_2O

F

1) 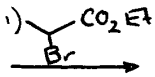

$+ Zn^{\circ}$, Et_2O
2) ADD F
3) H_2O

G

e) 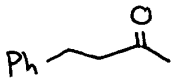

1) CH_2O, Me_2NH, $H^+_{(CAT)}$

H

1) MeI
2) $HO^{\ominus}$

I

1) $(\text{—})_2CuLi$, Et_2O
2) H_2O

J

f) 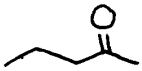

+ PhCHO $\xrightarrow{H_3O^{\oplus}, \Delta}$

K

1) LDA, THF, -78°
2) Me_3SiCl

L

1) 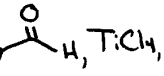

, $TiCl_4$, CH_2Cl_2, -78°
2) H_2O

M

g) 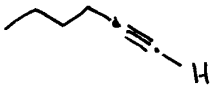

1) MeLi, Et_2O
2) 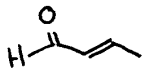

3) H_2O

N

H_2, $Pd/CaCO_3$
PbO, Quinoline

O