PRACTICE PROBLEMS, TEST # II

1) SHOW BY EQUATION HOW YOU WOULD PREPARE THE INDICATED PRODUCTS FROM THE GIVEN STARTING MATERIALS.

a) 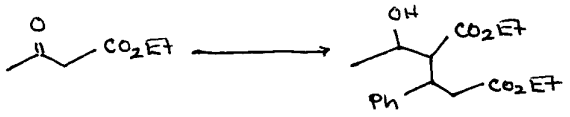

b) 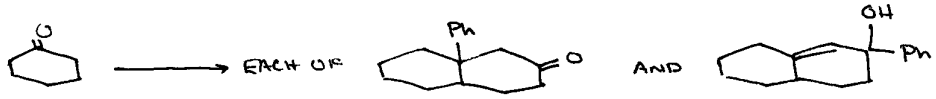

c) 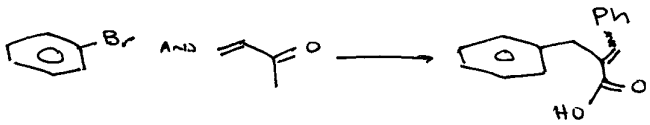

d) 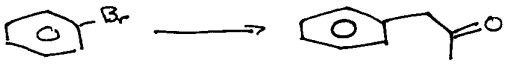

e) 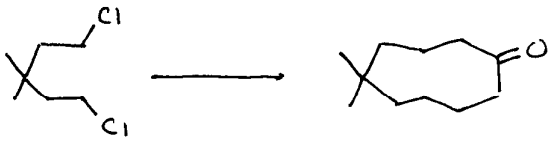

f) 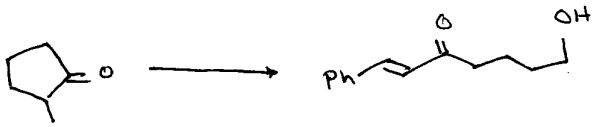

g) 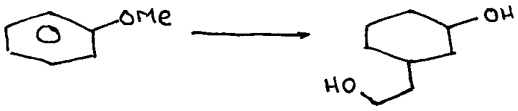

2) PROPOSE THE MAJOR PRODUCT FOR EACH OF THE FOLLOWING.

a) 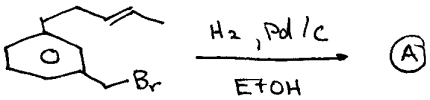

b) 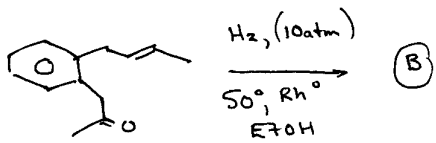

c) 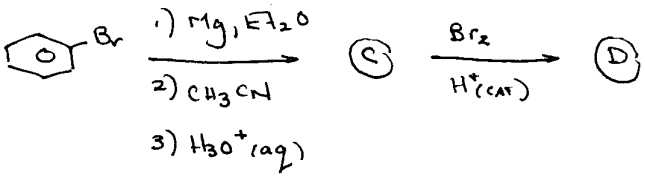

d) 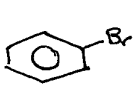

1) 2 equiv Li, Et_2O
2) CO_2
3) H_3O^+ (aq)

(E)

1) $SOCl_2$
2) Me_2CuLi, Et_2O

(F)

1) 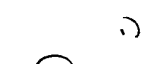

, Zn°, Et_2O
2) ADD (F) NOW
3) H_2O

(G)

e) 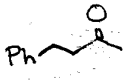

1) CH_2O, Me_2NH, H^+ (CAT)

(H)

1) MeI
2) $HO^\ominus$

(I)

1) $(\rightarrow)_2CuLi$, Et_2O
2) H_2O

(J)

f) 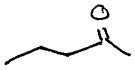

+ PhCHO $\xrightarrow{H^+, \Delta}$ (K)

1) LDA, THF, −78°
2) Me_3SiCl

(L)

1) 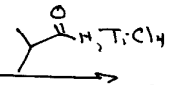

CH_2Cl_2, −78°
2) H_2O

(M)

g) 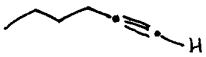

1) MeLi, Et_2O
2) 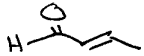

3) H_2O

(N)

H_2, Pd / Ca_2CO_3
PbO, QUINOLINE

(O)

h) 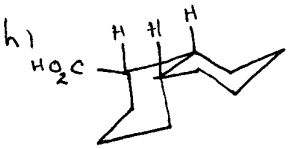

1) $SOCl_2$, BENZENE
2) Me_2CuLi, Et_2O
3) 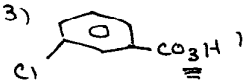

, CH_2Cl_2

(P)

i) 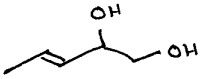

excess $CrO_3 \cdot 2pyr$
CH_2Cl_2

(Q)

j) 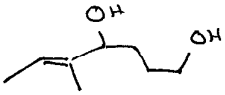

MnO_2, CH_2Cl_2, Δ

(R)

k) 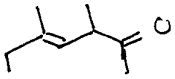

1) 1 equiv m CPBA, CH_2Cl_2
2) $PhS^-\ Na^+$
3) H_2O

(S)

l) 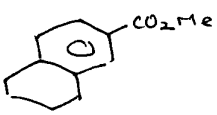

Na, $NH_3(l)$
MeOH

(T)